# Can I Buy It? Money Word Problems

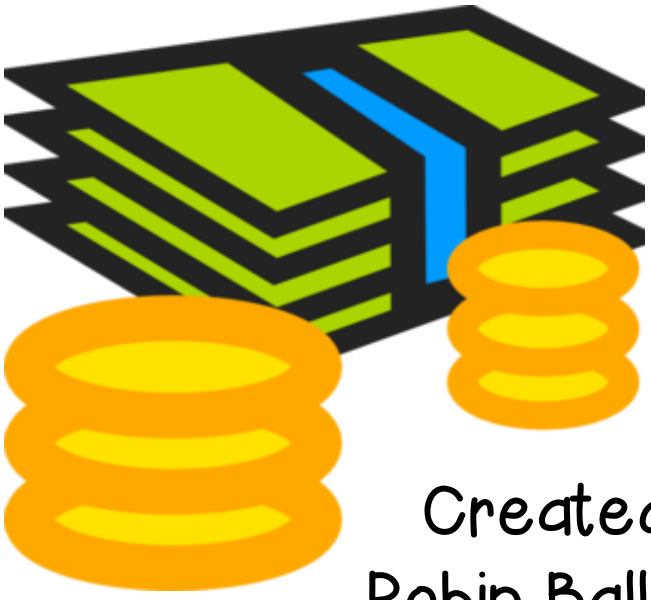

Created by
Robin Ballew at
Robin's Resources

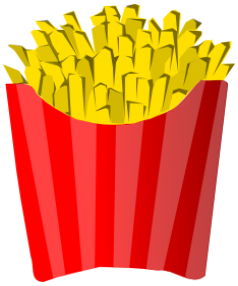

Kim has five one dollar bills. Does she have enough to buy one box of fries if they cost $2?

1

Chet has two five dollar bills. Can he buy two slices of pizza if they cost $3 each?

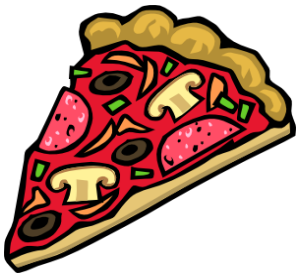

2

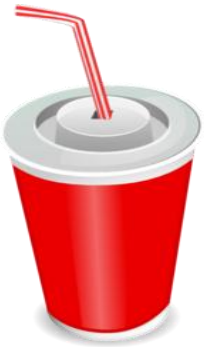

Amy has four quarters. Can she buy a soda that costs $1?

3

Cupcakes cost $1 each. Can Zack buy a dozen of them with two five dollar bills?

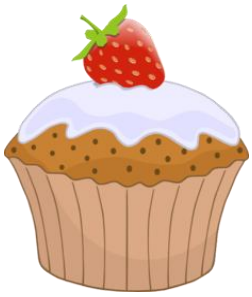

4

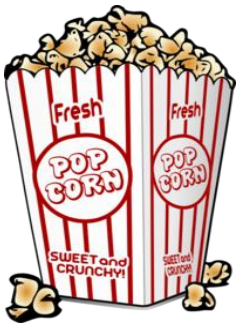


Mom wants to buy 3 bags of popcorn that cost $3 each. Is a $10 bill enough to pay for the popcorn?

5

Giant lollipops cost $1. How many can Mike buy if he has three one dollar bills?

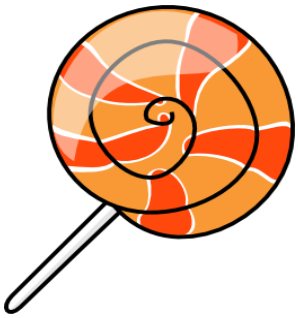

6

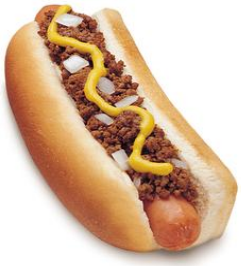

Hot dogs cost $2 each. How many can Sara buy with a $5 bill?

7

Juice boxes cost $1 each. Can Nick buy two of them with seven quarters?

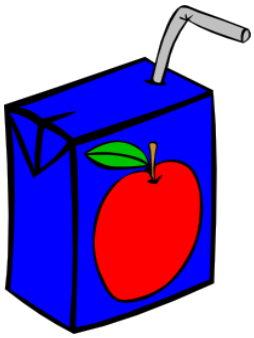

8

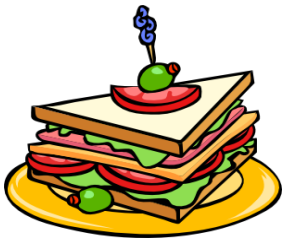

Sandwiches cost $3. Can Kate buy two of them with five one dollar bills?

9

Chad is really thirsty. Lemonade costs $2. How many cups can he buy with $5?

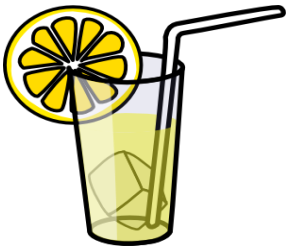

10

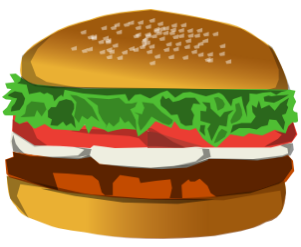

A hamburger costs $2. Dad needs to buy 6 of them. How much will the hamburgers cost altogether?

11

Ben has nine quarters. If an ice cream cone costs $2, does he have enough money?

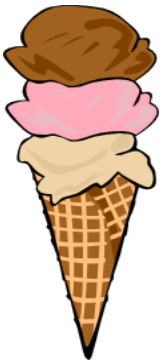

12

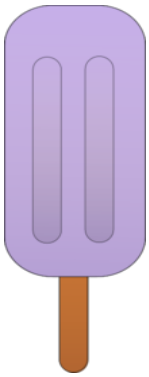

Popsicles cost 75 cents. Can Megan buy one if she has two quarters?

13

John and his brother both want cotton candy. It costs $2. Can they both buy some if they have eight quarters?

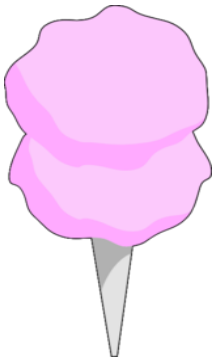

14

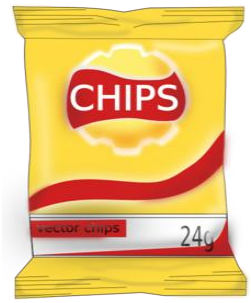


Emma wants to buy chips that cost $2 for her five friends. Can she buy 5 bags of chips if she has $9?

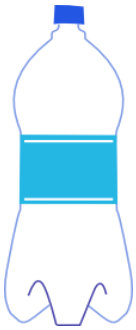

15

Bottles of water cost $3. How many can DJ buy with twelve dollars?

16

1

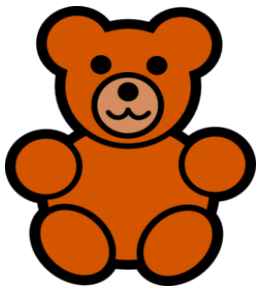

Teddy Bears $5

Amy wants to buy both her cousins a bear. Can she do this if she has a five dollar bill and three one dollar bills?

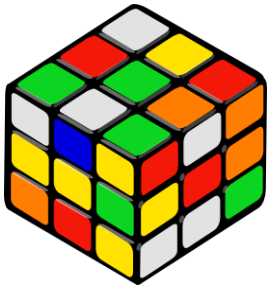

2

Can Jan buy a puzzle cube with 3 one dollar bills and 4 quarters?

Puzzle Cubes $4

3

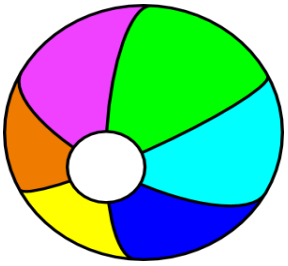

Beach Balls $2

Carter is having a pool party. He wants to buy one beach ball for each guest. If a dozen guests are invited, how much will the balls cost altogether?

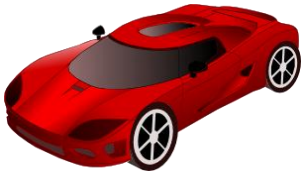

4

Rob got a ten dollar bill for taking care of the neighbor's dog and two five dollar bills for his birthday. Can he buy a remote control car?

Remote Control Cars $17

5

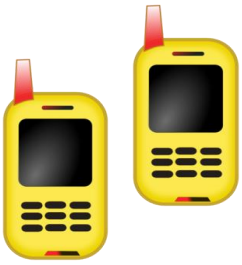

Walkie Talkie Set $25

Kayla is saving her allowance. She has ten one dollar bills and two five dollar bills so far. Does she have enough to buy the walkie talkies today?

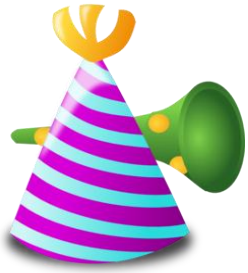

6

Jen is having a birthday party with 8 guests. How much will it cost to buy party favors for all her guests?

Party Favors $4

7

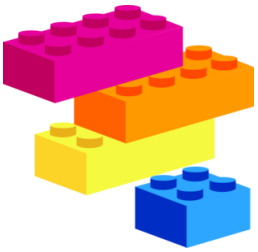

Building Blocks $35

Jack got one $20 bill from his uncle for his birthday. He earned 2 ten dollar bills for good grades. Can he buy the building block set?

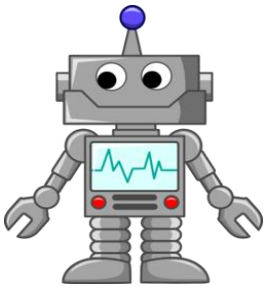

8

Jill and Will each want a talking robot. If Jill has 2 five dollar bills and Will has 5 one dollar bills, do they have enough money to buy two robots?

Talking Robot $15

9

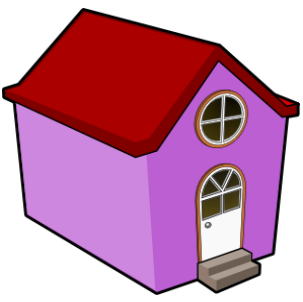

Doll House $100

Ella is helping her aunt in the garden for ten dollars a week. If Ella wants to buy the doll house, how many weeks will it take her to save enough money?

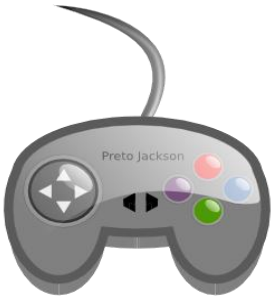

10

Lana needs a new video game controller. Can she buy one with a ten dollar bill and three one dollar bills?

Video Game Controller $20

11

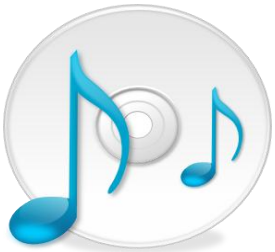

Music CDs $10

Kit wants to buy some music CDs. How many can she buy with 4 five dollar bills?

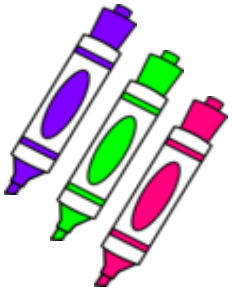

12

Rick wants a new set of markers. If he saves $4 a week, how long will it take to save enough money?

Marker Set $12

13

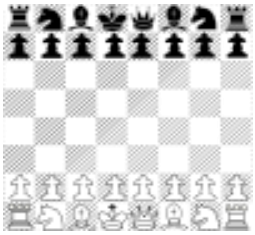

Chess Set $22

Ben and Jen want to buy a chess set. If they have 1 ten dollar bill, 1 five dollar bill and 3 one dollar bills, can they buy the set?

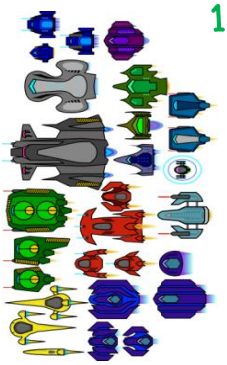

14

Matt has saved 5 one dollar bills and 2 ten dollar bills. How many Space Flyers can he buy?

Space Flyers $4 each

15

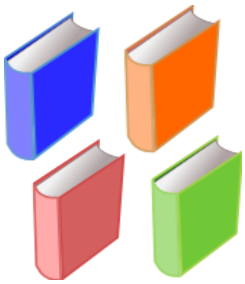

The Lonely Dragon books $10 each

Dusty wants to read all four books about the Lonely Dragon. If he saves $5 a week, how many weeks will it be until he can buy all four books?

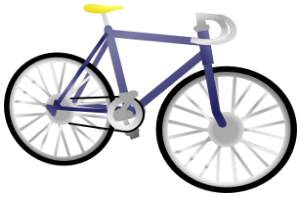

16

Cade wants a new bike. He earns $25 from helping his uncle. His parents give him $50 for his birthday. Does he have enough to buy the bike?

Bicycle $100

# Can I Buy It? Money Word Problems
## Answer Key

### Set 1 - Snacks

1. Yes
2. Yes
3. Yes
4. No
5. Yes
6. 3 lolipops
7. 2 hot dogs
8. No
9. No
10. 2 cups
11. $12
12. Yes
13. No
14. No
15. No
16. 4 bottles

### Set 2 - Toy Store

1. No
2. Yes
3. $24
4. Yes
5. No
6. $32
7. Yes
8. No
9. 10 weeks
10. No
11. 2 CDs
12. 3 weeks
13. No
14. 6 space flyers
15. 8 weeks
16. No

## Instructions

Read each problem and find the answer.

Robin's Resources

Thanks for downloading my Can I Buy It? word problems. I hope your students enjoy using this! I appreciate positive feedback, and please let me know if you find any errors.

All clip art is public domain from www.clker.com

The fonts used are Happy Days and Chunky by Jen Jones of Hello Fonts.